Resonance®
Educating for better tomorrow

INDIAN OLYMPIAD QUALIFIER IN BIOLOGY (IOQB) 2020-2021

conducted jointly by

HOMI BHABHA CENTRE FOR SCIENCE EDUCATION (HBCSE-TIFR)

and

INDIAN ASSOCIATION OF PHYSICS TEACHERS (IAPT)

PART II: INDIAN NATIONAL BIOLOGY OLYMPIAD (INBO)

HOMI BHABHA CENTRE FOR SCIENCE EDUCATION (HBCSE-TIFR)

QUESTIONS & SOLUTIONS (PART-A)

Sunday, March 13, 2022 | Time: 2 Hours | Max. Marks : 100

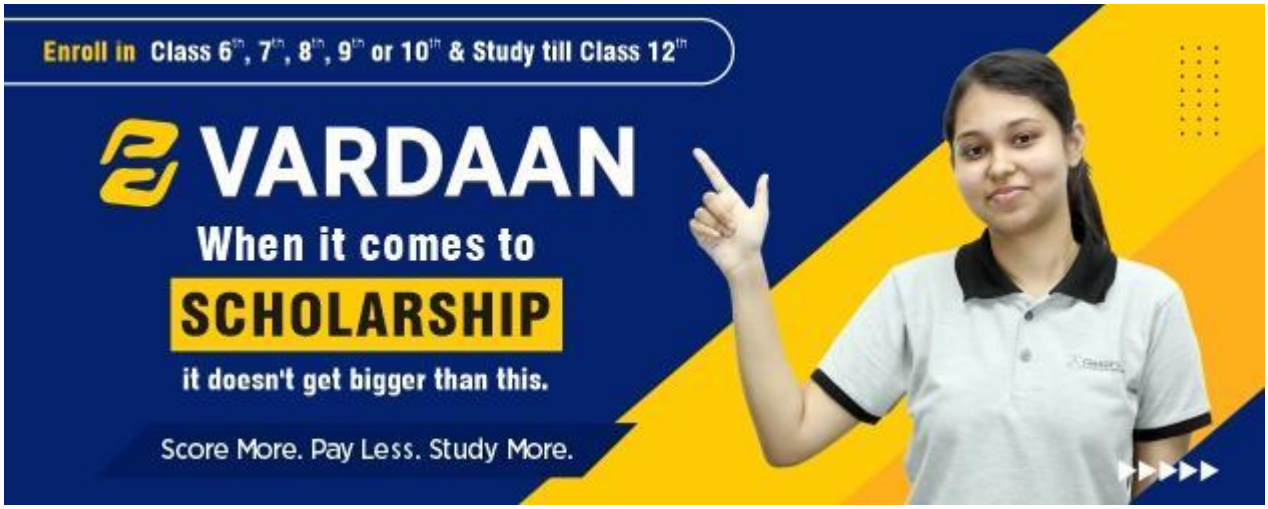

Resonance Eduventures Ltd.

Reg. Office & Corp. Office : CG Tower, A-46 & 52, IPIA, Near City Mall, Jhalawar Road, Kota (Raj.) - 324005

Ph. No.: +91-744-2777777, 2777700 | **FAX No. :** +91-022-39167222

To Know more : sms **RESO** at **56677** | **Website :** www.resonance.ac.in | **E-mail :** contact@resonance.ac.in | **CIN :** U80302RJ2007PLC024029

Toll Free : 1800 258 5555 **7340010333** facebook.com/ResonanceEdu twitter.com/ResonanceEdu www.youtube.com/resowatch blog.resonance.ac.in

This solution was download from Resonance IOQB-2021 Solution portal

INSTRUCTIONS

The question paper is divided into Sections A and B. All answers should be **written in the answer booklet only** which will be collected at the end of the examination. The question paper need not be submitted to the examiner.

Before starting, ensure that you have received a copy of the question paper containing a total of 25 numbered pages.

Section A

- Section A consists of 21 questions carrying 1 point each.
- All 21 questions are of multiple choice type, with only one correct answer for each question.
- Mark the correct answer with '✓' in the answer booklet provided. The correct way of marking is shown below. Use a pen to mark your answer.

Q. No.	a	b	c	d
		✓		

- Each wrong answer will have negative marking as indicated in the scoring key.

Section B

- Section B consists of 29 questions with a total of 79 points.
- The points for the questions in Section B vary depending on the number of answers and the complexity of the question. These points have been indicated along with the question.
- Contradictory answers will not be considered for marking.

SCORING KEY

NO. OF CORRECT ANSWERS: X

NO. OF INCORRECT ANSWERS: Y

SCORE: **SECTION A: 3X – Y**

SECTION B: 3

Question Paper Code: 25

SECTION-A

1. Well-defined pores in the nuclear membrane mediate the tightly regulated bidirectional transport between the nucleus and cytoplasm, The green fluorescent protein (GFP) is smaller than ~40kDa and can pass freely through these pores. In an experiment, cells were incubated with GFP and then treated with reagent 'X'. Visualization of these cells showed a strong signal for GFP in the cytoplasm. The following statements are made regarding the possible models of action of 'X.'

I. Blocking the nuclear pores.

II. Inhibition of the active import process.

III. Increased affinity of GFP for a histone protein.

IV. Inhibition of the export process.

Pick the correct option.

(a) Only I (b) Only II and III (c) Only I, III and IV (d) Only I, II and III

Ans. **(a)**

2. Cells respond to contacts and soluble cues from neighboring cells by the process of cellular signalling. The cell signalling must involve a stimulus / ligand / signal, a plasma membrane receptor, and signalling proteins downstream of the receptor. If a receptor–bearing cell fails to signal, which among the following could be the reasons for the lack of signaling?

i. Receptor lacking the extracellular domain.

II. Receptor lacking the intracellular domain.

III. Exclusively intracellular nature of the stimulus.

iv. Overexpressed positive-signalling-pathway proteins.

Options :

(a) i and iii only (b) ii and iii only (c) iv only (d) i, ii and iii

Ans. **(d)**

3. Intermediate filaments (IFs) are a type of cytoskeletal elements found inside cells. When a cell undergoes mitosis, IFs disassemble by the process of phosphorylation of IF constituent proteins. If a cell is treated with phosphatase (capable of removing phosphate) inhibitor and stages of the cell cycle are assessed, which one of the following statements would be true? Note: A population of cells not treated with phosphatase inhibitor served as the control (untreated sample).

(a) There will be more cells in mitosis compared to that in the untreated sample.

(b) There will be fewer cells in mitosis than in the untreated sample.

(c) There will be no difference in the number of cells in various stages of cell cycle between phosphatase treated and untreated samples.

(d) Cells cease to grow and will not divide due to this inhibition.

Ans. **(a)**

4. The flowchart below indicates the formation of Spermatozoa from Spermatogonia following division (meiosis and mitosis) and maturation events. These events are listed as I to IV, and the ploidy levels of some stages are mentioned in the parentheses.

Spermatogonia (2n)
↓ (I)
Primary Spermatocyte
↓ (II)
Secondary spermatocyte
↓ (III)
Spermatid
↓ (IV)
Spermatozoa (n)

Pick the option which correctly matches each event.

(a) (I)- Maturation, (II)- Meiosis, (III)- Maturation, (IV) – Mitosis
(b) (I)- Mitosis, (II)- Meiosis, (III)- Mitosis, (IV) – Maturation
(c) (I)- Meiosis, (II)- Mitosis, (III)- Mitosis, (IV) – Maturation
(d) (I)- Maturation, (II)- Meiosis, (III)- Mitosis, (IV) – Mitosis

Ans. **(b)**

5. The addition of a natural product to a growing monolayer of cells has been found to exclusively inhibit nuclear import, This treatment will most potently affect which one of the following processes?

(a) mRNA export and fresh protein synthesis
(b) Cellular signalling leading to mRNA formation
(c) Synthesis of rRNA and new ribosomes
(d) Nuclear pore distribution on the nuclear envelope

Ans. **(b)**

6.

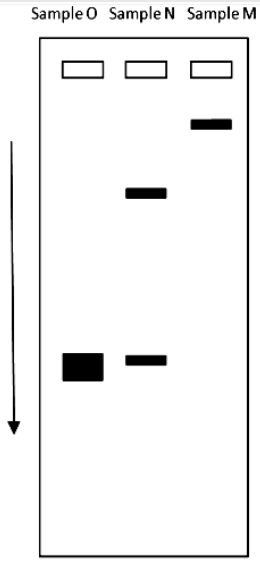

A sample of plasmid DNA was divided into 3 tubes M, N and O. Restriction enzyme (RE) 1 was added to tube M; RE 2 was added to tube N arid a mixture of RE 1 and RE 2 was added to tube O. After incubation of the tubes for 1 hour at 37°C, the samples from the tubes were loaded into agarose gels and electrophoresis was carried out. The relative positions of the DNA fragments after electrophoretic separation are shown. Note that both enzymes had at least one restriction site on the treated DNA molecule. (Arrow indicates direction of migration of bands.)

Which of the following can be deduced from the results?

(a) Both enzymes have more than one restriction sites.

(b) Restriction site of enzyme 1 corresponds/ overlaps with restriction site of enzyme 2.

(c) Restriction sites of enzyme 2 are equidistant from each other.

(d) Restriction sites of enzyme 1 and 2 are equidistant from each other.

Ans. **(d)**

7. Earl Sutherland, Edwin Krebs and Edmand Fischer were studying the activation of liver enzyme 'glycogen phosphorylase' by the hormone epinephrine. Glycogen phosphorylase hydrolyses stored glycogen in liver to increase blood glucose level in a fight or flight response. It is always present in an inactive form in the liver cell cytoplasm. In an experiment, they separated homogenized liver tissue into two test tubes. TT1 containing cytoplasm and TT2 having buffer solution suspended with broken cell membrane only. They added epinephrine to TT2 and incubated for a certain time. It was followed by high speed centrifugation for settling of the membrane fraction. The supernatant was used for further experiments. When a few drops of this supernatant were added to TT1, the active form of glycogen phosphorylase was detected. On the other hand, when epinephrine was added directly to TT1, no enzyme activity was detected. Which of the following can be correctly concluded from this experiment?

(a) Epinephrine directly binds to enzyme glycogen phosphorylase and functions as an activator.

(b) The enzyme has sites for both epinephrine and membrane protein. The activation occurs only when both bind to the enzyme.

(c) Soluble messenger molecules formed in TT2 after addition of epinephrine are involved in enzyme activation.

(d) Epinephrine synthesis is upregulated in TT2 and this directly acts as an activator in TT1.

Ans. **(c)**

PLANT SCIENCES (4 points)

8.

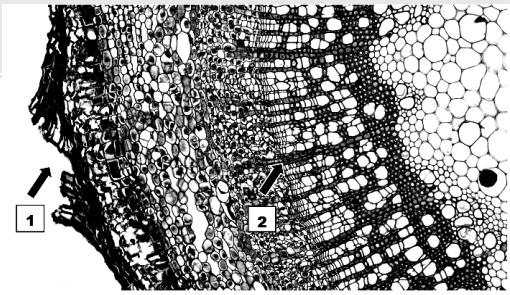

The figure depicts a transverse section of stem of a plant stained suitably to view various micromorphological features. Find the appropriate statement. that would explain the functions of structures marked 1 and 2.

(a) 1 helps in gaseous exchange between atmosphere and inner plant tissue while 2 helps transfer of aqueous material horizontally,

(b) 1 helps in gaseous exchange including transpiration while 2 helps mainly in storage of starch grains and forms a connection between cambium and cork cambium. .

(c) 1 helps in salt exudation while 2 primarily forms a support structure to hold conducting vessels together in tall plants.

(d) 1 helps in preventing desiccation of inner plant tissues while 2 is generally formed due to accumulation of waste products that get solidified over time in mature plants.

Ans. **(b)**

9.

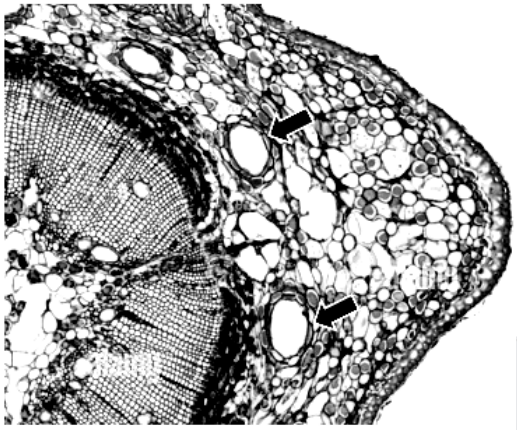

Select the appropriate statement that correctly explains the structure pointed by arrows in the figure which depicts transverse section passing through medulla of a stem.

(a) These are spaces formed due to secondary growth in a mature stem.
(b) These are ducts that allow flow of aromatic and antiseptic secretions in a mature stem.
(c) These are spaces formed due to loss of conducting elements in an old stem.
(d) These are ducts that would eventually get filled with starch and other reserve food materials, as the stem matures.

Ans. **(b)**

10. Karl Hamner and James Banner of University of California were checking the effect of varying day length on flowering in Cocklebur plants. They ran two sets of conditions where first they kept the day length (light regime) constant and changed the duration of darkness (dark regime). They got the following results:

Light regime (hr)	Dark regime (hr)	Effect observed
16	7	No flowering
	8	
	9	
	10	Flowering
	11	

In the second set of conditions, they varied the day as well as night regimes as shown below for plant sets P - S.

Plant Set	Light time (hr)	Dark Time (hr)
P	17	12
Q	10	9
R	12	6
S	13	14

The set/s of plants that would show flowering is/are:

(a) Only S (b) P and Q (c) Q and R (d) P and S

Ans. **(d)**

11. The concentrations of some essential elements in plants vary according to their need in the various physiological activities. Which of the following correctly depicts the relative concentration of different elements in a typical plant?

(a) K> S > Cl > Cu (b) Cl > K > S > Cu (c) S > Cl > Mu > K (d) K> Cl > Cu > S

Ans. **(a)**

ANIMAL SCIENCES (1 point)

12. Type I diabetes mellitus is a complex disorder where individuals are insulin deficient. However, not all types of cells or tissues in the body are insulin sensitive and this can have an effect on their function in an untreated patient. Mark the correct pair of property of a tissue and the effect.

(a) Liver cells - sensitive to insulin → lead to glycogenesis.
(b) Brain cells - insensitive to insulin → lead to comatose state.
(c) Satiety centre neurons - sensitive to insulin → polyphagia
(d) Intestinal villi cells - insensitive to insulin → mal-absorption of glucose

Ans. **(c)**

GENETICS & EVOLUTION (6 points)

13. Consider a rare species of Himalayan mole in which males can be of three phenotypes: big sized (alpha), medium sized or small sized (sneaky). The alpha males compete out other males by strength and mate with females. The sneaky males have the character of sneaking into the alpha males territories and mating with the females. The medium males are stronger than the sneaky males but weaker than the alpha males.

Given these conditions, if all three types of moles in the same proportion are put together at the same location, which of the following will be true?

(a) Alpha and sneaky males will have equal reproductive fitness.
(b) Medium-sized males will have the least reproductive fitness.
(c) Sneaky males will have the least reproductive fitness.
(d) Medium-sized and sneaky males will both have equally low reproductive fitness

Ans. **(b)**

14. You come across a 200-year-old lab journal of an eminent scientist. The journal describes the hunting behaviour of lions in Gir National park. This is a passage from the journal:

"These forests have two pre-dominant deer species - *Axis axis* and *Axis nervalis*. *A.axis* can run faster than *A.nervalis.* Surprisingly the lions hunt *A.axis* but avoid *A.nervalis*. I have investigated and discovered that *A.nervalis* has a neurotoxin that causes severe itching. Both the deer species have light brown spots and look similar to each other."

which of the following scenarios will be the **most beneficial to both** the deer populations?

(a) Similar large populations of *A.axis* and *A.nervalis*
(b) Larger population of *A.axis* and smaller population of *A.nervalis*.
(c) Smaller population of *A.axis* and larger population of *A.nervalis*.
(d) One of the species develops a distinctly different spot pattern.

Ans. **(c)**

15. You have identified three mutations in fruit fly *Drosophila melanogaster*. Flies that are homozygous for "y" mutant gene have yellow body (wild-type have tan body). Flies that are homozygous for "ey" mutant gene are eyeless (wild-type have red eyes). Flies that are homozygous for "sw" mutant gene have short wings (wild-type have long wings). (Note: All mutant phenotypes are recessive. Wild-type genes are denoted by superscript '+' and mutants by '–'. For example, tan body will be denoted as y^+ and yellow body as y^-.) You mate flies from two true-breeding strains (F0, parental flies), and get progeny F1 flies that have tan body, red eyes and long wings. You take the females from F1 generation and mate them to males that have yellow body, eyeless, short wings. In F2 you collect 1000 flies and find the following:

* Tan body, eyeless, long wings: 485 flies
* Yellow body, red eyes, short wings: 468 flies
* Tan body, eyeless, short wings: 22 flies
* Yellow body, red eye, long wings: 25 flies

Which population set is a result of recombination?

(a) Tan body, eyeless, long wings & Yellow body, red eyes, short wings
(b) Tan body, eyeless, short wings & Yellow body, redeyes, long wings
(c) Tan body, eyeless, long wings & Yellow body, red eyes, long wings
(d) Tan body; eyeless, short wings & Yellow body; red eyes, short wing

Ans. **(b)**

16. 'A' represents the dominant allele and 'a' represents the recessive allele of a pair. If, in 1000 Offspring, 500 are 'aa' and 500 are of some other genotype, which of the following are most probably the genotypes of the parents?

(a) Aa and Aa (b) Aa and aa (c) AA and Aa (d) AA and aa

Ans. **(b)**

17. A cross between two true breeding lines one with dark blue flowers and one with bright white flowers produces F1 offspring that are light blue. When the F1 progeny are selfed, a 1:2:1 ratio of dark blue to light blue to white flowers is observed. What genetic phenomenon is consistent with these results?

(a) Epistasis (b) Incomplete dominance
(c) Codominance (d) Inbreeding depression

Ans. **(b)**

18. Epistasis occurs when one gene alters the phenotypic effect of another gene. In a breed of dogs, Labrador retrievers, the E/e gene determines the expression of the B/b gene. Thus, a dog with alleles B and E is black; a dog with alleles bb and E is brown while a dog with ee is yellow, regardless of its B/b allele. If two dogs that are heterozygous for both genes mate, the phenotypic proportion of yellow puppies will be.

(a) 1/2 (b) 1/4 (c) 3/16 (d) 9/16

Ans. **(b)**

ECOLOGY (2 points)

19.

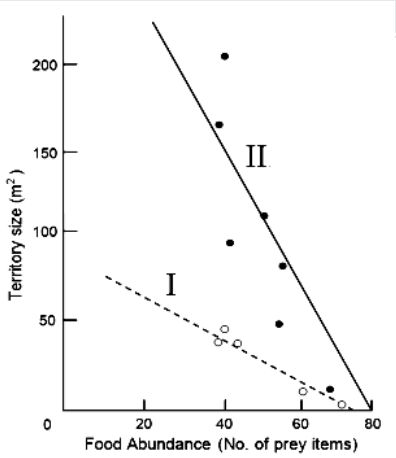

Graphs I and II, respectively, most likely indicate: .

A trend of territory size and food abundance is shown in the graph.

(a) Winter and summer season (b) Arid and evergreen habitat
(c) Juvenile and adult animal (d) Female and male animal

Ans. **(c)**

20.

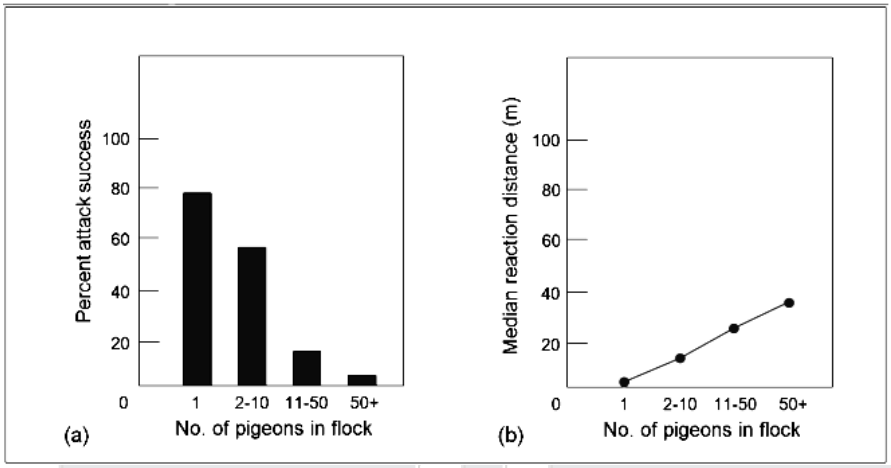

The graphs below depict the relation between the flocking behavior by pigeons (prey) and predation of pigeons by hawk (predator)

Which of the following statements is NOT true for the results shown in the graph?

(a) Percent attack success of hawk decreases with increase in flock size of pigeon.

(b) The median reaction distance for pigeon increases with increase in members in the flock.

(c) Percent attack success and median reaction distance are directly proportional to each other.

(d) The hawk is least likely to be detected with a smaller number of pigeons in the flock.

Ans. **(c)**

BIOSYSTEMATICS (1 point)

21. Which one of the following options is a combination of a derived trait and ancestral trait respectively?

(a) Absence of teeth in turtles and presence of teeth in reptiles.

(b) Presence of teeth in mammals and absence of teeth in birds.

(c) Absence of teeth in birds and absence of teeth in turtles.

(d) Presence of teeth in reptiles and presence of teeth in mammals .

Ans. **(a)**

SECTION-B

CELL BIOLOGY (15.5 points)

22.

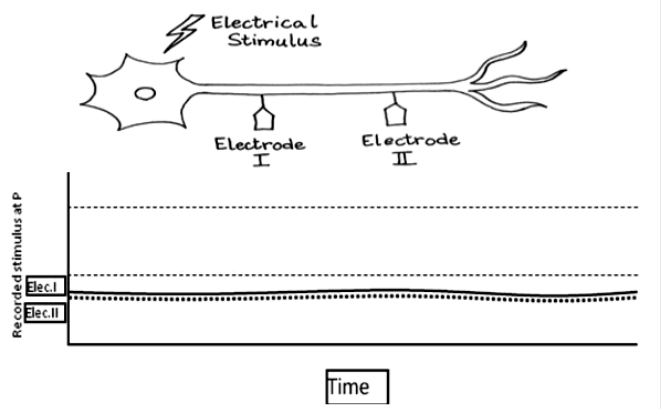

The stimulus received from external factors like heat, pressure, odour, movement and current generates impulse which travels rapidly along the length of a neuron. This transmission of impulse is not a simple. electric current but it is an electrochemical change propagating through the length of an axon. This is how the neurons communicate the stimulus to another neuron or effector organ. Consider a situation where an isolated neuron from Aplysia (sea slug) having a long axon is placed under experimental condition. Two electrodes (I and II) are placed several centimeters apart on the surface of the axon. They are connected to the recording equipment. During an experiment, an extremely small electrical stimulus (P unit) was applied to the cell body. It did not create any response as is shown in the figure below. When the intensity of stimulus gradually was increased upto a certain level (Y unit), response was recorded.

At unit P there was no response recorded by both electrodes. Solid line and dotted line Indicate responses detected by electrodes I and II respectively.

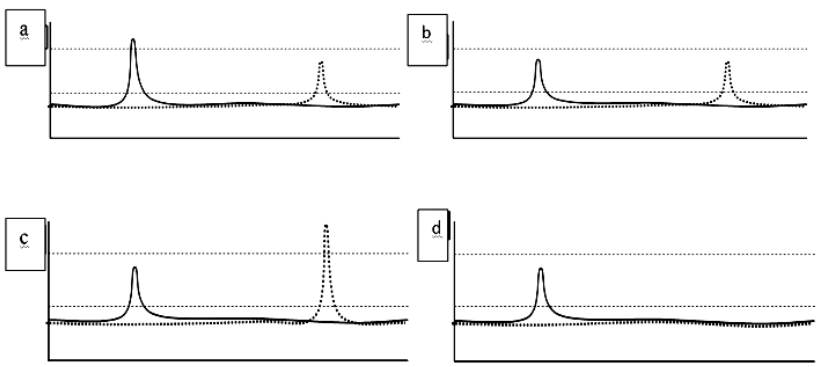

(A) Which one of the given graphs correctly represents the recorded response by the two electrodes to the stimulus of 'Y' intensity? Choose the correct option and put a tick mark in the appropriate box.

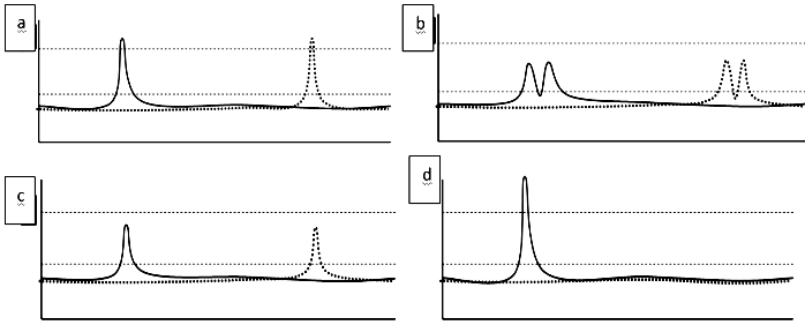

(B) Which graph correctly shows the response if the stimulus intensity increased to 2Y units?

Ans.

(A)

a.	b.	c.	d.
	✓		

(B)

a.	b.	c.	d.
		✓	

23. If nucleotides were arranged at random in a piece single-stranded RNA 106 nucleotides long, and if the base composition of this RNA was 20% A, 35% C, 15% 'P, and 30% G, how many times would you expect the specific sequence **5'~ACCG-3'** to occur?

Ans. ____**7350**

24.

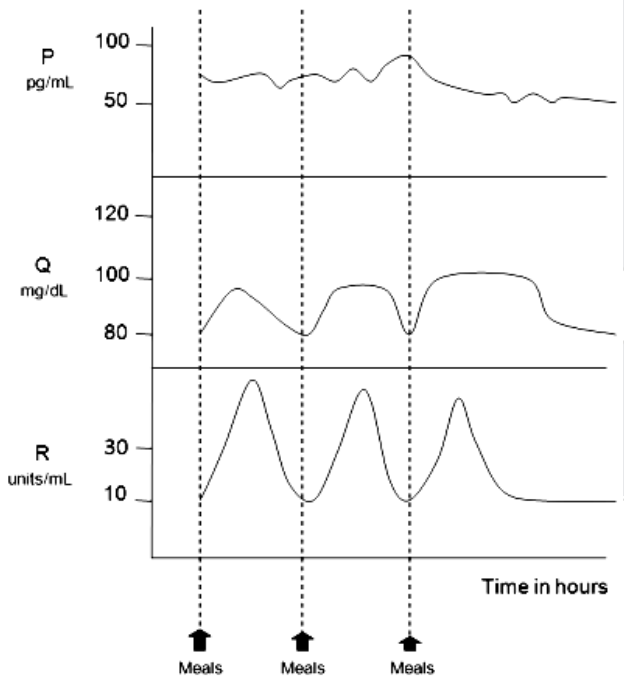

The 24 hour cycle of concentrations of three compounds P, Q and R in blood plasma are indicated in the graph.

Note the changes in the levels of these compounds after each meal and identify the compounds P, Q and R. Choose from the options given below and fill in the blanks.

Options:

a. Glucose b. Glucagon c. Insulin d. ATP

Ans. **P: ___B____** **Q: ___A____** **R: ___C____**

25. In an experiment involving bacteriophages, the following steps were followed:

(i) Bacteria growing on media containing radioactive sulphur (^{35}S) were infected with T2 bacteriophage.

(ii) The virus particles were then separated from the bacteria, washed arid used to infect fresh. bacteria grown in media with non-radioactive sulphur.

(iii) After a few minutes, the tube was vigorously agitated to detach viruses from the bacterial cells.

(iv) Centrifugation was carried out so as to separate the bacteria and viruses as two fractions in the tube.

(v) Presence of ^{35}S was checked for in the tube by checking for radioactivity in each fraction.

Mark the following statements as true or false by putting tick marks (✓) in the appropriate boxes.

a. ^{35}S will be detected in both the pellet as well as the supernatant.

b. ^{35}S will be detected in the pellet of the tube since bacterial proteins will get radiolabeled.

c. ^{35}S will be detected in the bacteria due to the insertion of the viral genome.

d. ^{35}S will be detected in the supernatant viral fraction.

e. ^{35}S will be detected in the proteins present in the pellet.

f. ^{35}S will label the viral proteins but not the nucleic acid.

Ans.

	a.	b.	c.	d.	e.	f.
True				✓		✓
False	✓	✓	✓		✓	

26. Major features/steps in the cell signalling pathway leading to changes in cell activity are listed below.

(i) Signal is amplified.

(ii) Protein kinase activity is enhanced.

(iii) Synthesis of specific protein is turned on.

(iv) Binding with signal changes receptor conformation.

(v) Action of protein alters cell activity.

(vi) Phosphorylation alters the function of responder protein.

(vii) Transcription factor is activated.

Arrange the steps in the correct order and fill the appropriate step numbers in the boxes.

Ans.

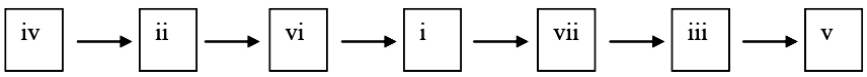

27.

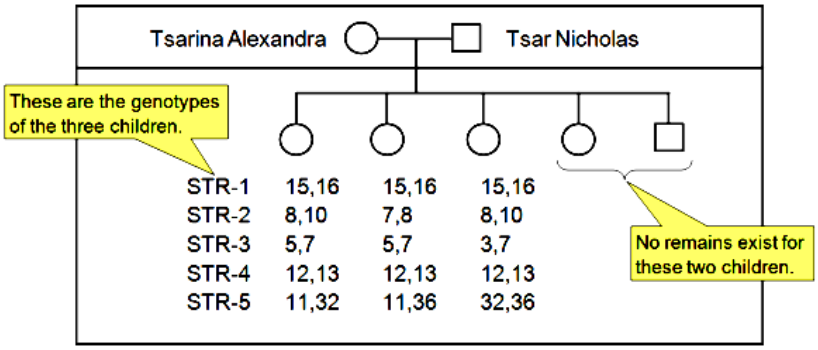

The skeletal remains of Tsar Nicholas II, his wife Tsarina Alexandria and three of their children were found in 1991 and subjected to DNA fingerprinting. Five Short Tandem Repeats (STRs) were tested and the results for the samples of the children are shown below.

Analyse the results and indicate if each of the statements is True or False by putting tick marks (✓) in the appropriate boxes.

a. The mother and father both are homozygous for STR-2.

b. If the Tsarina is heterozygous for STR-1, then the Tsar could either be heterozygous or homozygous.

c. Either Tsar or the Tsarina could be homozygous for STR–3.

d. Both parents are heterozygous for STR-5.

Ans.

	a.	b.	c.	d.
True		✓	✓	✓
False	✓			

PLANT SCIENCES (12 points)

28. A researcher was carrying out a study on the organ identity genes in Arabidopsis flowers.Genes A, B and C in flowers code for subunits of transcription factors which are active as dimers. Gene regulation in these cases is combinatorial - that is, the composition of the dimers determines which other genes will be activated by the transcription factor. For example, a dimer made up of only transcription factor A would activate transcription of the genes that make sepals; a dimer made up of A and B would result in petals, and so forth. A schematic of the organs developed in the four whorls of a wild type Arabidopsis flower is shown below.

	Whorl 1	Whorl 2	Whorl 3	Whorl 4
Genotype/Genes transcribed		B	B	
	A	A	C	C
Phenotype	Sepals	Petals	Stamens	Carpels

The researcher carried out different sets of experiments in which either gene A, B or C were mutated leading to loss of function and/or the promoter of the respective mutated gene was coupled to some other gene. Three experimental conditions are listed below. For each experiment, fill in the table with the expected gene/s transcribed in each whorl and the corresponding phenotypes.

Note: Points will be given only for every completely correct whorl

(A) **Experiment 1:** Mutation of class A genes and coupling of promoter for gene A to gene C.

(B) **Experiment 2:** Mutation of class B genes.

(C) **Experiment 3:** Mutation of class C genes and coupling of promoter for gene C to gene A.

Options for genes: A/B/C.

Options for Phenotypes: Sepals/Petals/Stamens/Carpels.

Ans. (A) **Experiment 1:** Mutation of class A genes and coupling of promoter for gene A to gene C

	Whorl 1	Whorl 2	Whorl 3	Whorl 4
Gene/s transcribed		B	B	
	C	C	C	C
Phenotype	Carpels	Stamens	Stamens	Carpels

(B) **Experiment 2:** Mutation of class B genes

	Whorl 1	Whorl 2	Whorl 3	Whorl 4
Gene/s transcribed		---	---	
	A	A	C	C
Phenotype	Sepals	Sepals	Carpels	Carpels

(C) **Experiment 3:** Mutation of class C genes and coupling of promoter for gene C to gene A.

	Whorl 1	Whorl 2	Whorl 3	Whorl 4
Gene/s transcribed		B	B	
	A	A	A	A
Phenotype	Sepals	Petals	Petals	Sepals

29.

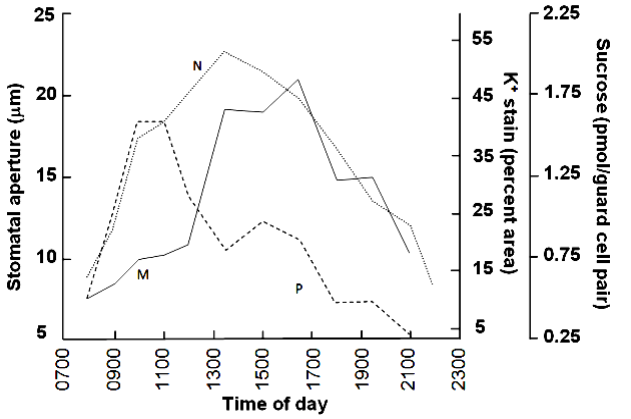

Transpiration in plants is directly related to the opening and closing of stomata. The solute concentration in the guard cells plays an important role in this. The diagram below depicts the changes in (i) the size of the stomatal aperture, (ii) the sucrose concentration in the guard cells and (iii) K+ ion concentration in the guard cells (as' % area of guard cell stained by a specific stain) in a tropical legume *Vicia faba*. Match these changes (i, ii and iii) correctly with the curves M, N and P below.

Choose the correct option and put a tick mark (✓) in the appropriate box.

a. i-M, ii-N, iii-P b. i-M, ii-P, iii-N c. i-, ii-M, iii-P d. i-N, ii-P, iii-M

Ans.

a.	b.	c.	d.
		✓	

30.

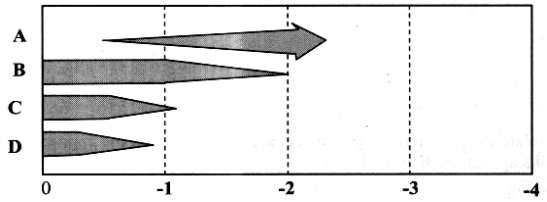

Various physiological processes that occur in plants have different sensitivity to changes in water potential. The graphic below shows the changes in physiological processes (A-D) due to dehydration. The thickness of the arrows corresponds to the magnitude of the physiological process.

Choose from the options given below and fill in the blanks with the appropriate number against the physiological processes indicated in A-D.

Options: (i) Cell wall expansion, (ii) Cell wall synthesis, (iii) Photosynthesis, (iv) Abscisic acid accumulation.

Ans. A: ___iv___ B: ___iii___ C: ___ii___ D: ___i___

ANIMAL SCIENCES (18.5 points)

31.

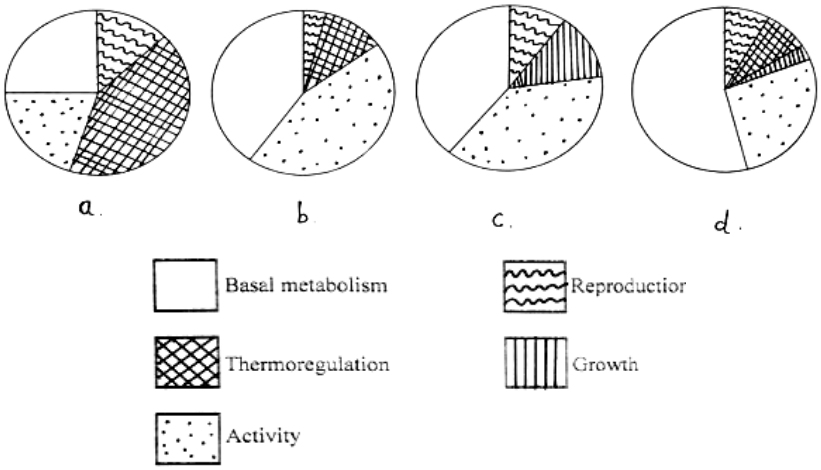

In animals, there are different factors like environmental conditions, size, thermoregulation, body growth in mature adults which affect the utilization of chemical energy obtained from the food. Typical annual energy budget of four adult terrestrial vertebrates varying in size and thermoregulatory strategies was studied. The table given below gives the information of a female human, a male Himalayan rabbit, a female house mouse and a female rat snake and the pie charts given show the annual energy expenditures for various functions as indicated by the patterns of the slices in the pie charts.

	Female human	Male Himalayan rabbit	Female house mouse	Female rat snake
Weight	50 kg	4 kg	25 g	4 kg
Annual energy expenditure Kcal/yr	8,00,000	3,40,000	4000	8000

Correlate the pie charts to the correct animals and fill in the appropriate alphabets in the blanks against each animal.

Ans. Female Human __d___ Male Himalayan rabbit __b___

Female house mouse __a___ Female rat snake __c___

32. Four patterns of ventilation are described below:

I. Hyperpnea: Increased respiratory rate and/or volume in response to increased metabolism.

II. Hyperventilation: Increased respiratory rate and/or volume without increase in metabolism.

III. Hypoventilation: Decreased alveolar ventilation.

IV. Tachypnea: Rapid breathing, increased respiratory rate with decreased depth.

Four conditions (a-d) are listed. Match each of the conditions with the correct patterns (I- IV) and fill in the blanks with the appropriate numbers.

Ans. a. Asthma ____III____

b. Exercise ____I____

c. Panting _____IV____

d. Blowing a balloon (activity of inflating a balloon) ____II____

33. Resistance to air passage through any human system such as the respiratory system depends on three main factors:

$R \alpha . L \eta / r^4$ where

R: resistance (to flow)

L: length of (respiratory) system

η : viscosity of substance (air) flowing through the system

r: radius of tubes in the system

What will happen to the respiratory efforts by a person in the three situations (I, II and II) given in the table? Fill in the table with the correct answers in the respective boxes.

Choose from the options provided. Only an entirely correct row will be awarded points.

Ans.

Situation	**Factor affected (Options: L/ η / r /None)**	**Value of this factor will (Options: increase/decrease/no change)**	**Breathing effort (Options: increase/decrease/no change)**
I. Person sitting in a closed room filled with steam	η	Increase	Increase
II. Person travelled to place much above the sea level	η	Decrease	Decrease
III. Person as a result of some pollen allergy caught cold with thick mucus accumulation/	r	Decrease	Increase

34. A trained swimmer knows that a short period of hyperventilation can allow him/her to extend the period he/she can spend under water. However, it is not considered a safe practice. A few statements about the mechanism and risk associated with this are given.

Mark each statement as true or false by putting tick marks (✓) in the appropriate boxes.

a. With increase in CO_2 concentration in lungs, the urge to breathe reduces.

b. Hyperventilation leads to a reduction of O_2 and CO_2 pressure in the lungs.

c. The blood pH increases as a result of hyperventilation and leads to increased affinity of hemoglobin for oxygen.

d. Incresed hemoglobin affinity for oxygen leads to hypoxia in the brain tissue leading to loss of consciousness.

Ans.

	a.	b.	c.	d.
True			✓	✓
False	✓	✓		

35.

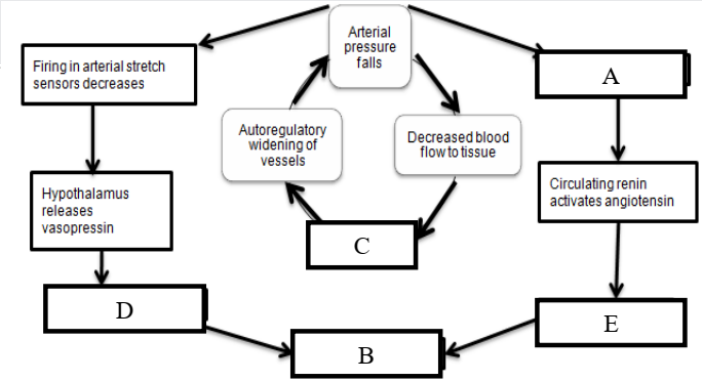

Drop in arterial blood pressure causes changes leading to autoregulatory widening of vessels leading to further decrease in pressure. This is taken care of by two mechanisms given in the representative figure.

Choose from the options given below and complete the figure by filling in the boxes with the appropriate alphabets.

A. Kidney releases rennin.

B. Arterial pressure rises.

C. Local accumulation of metabolic wastes.

D. Stimulates water reabsorption by kidneys.

E. Causes vessels to constrict.

Ans.

Firing in arterial stretch sensors decreases
Hypothalamus releases vasopressin
Arterial pressure falls
Autoregulatory widening of vessels
Decreased blood flow to tissue
Circulating rennin activates angiotensin

GENETICS & EVOLUTION (10.5 points)

36. You cross a true-breeding hairy elephant that cannot whistle with a true-breeding hairless elephant that can whistle. All the progeny (F1) are hairy elephants that can whistle. You mate F1 male and F1 female elephants and obtain the following result:

Hairy elephants that whistle: 319 elephants.

Hairy elephants that cannot whistle: 105 elephants.

Hairless elephants that whistle: 96 elephants.

Based on the results, indicate whether each of the following statements can be inferred or cannot be inferred by putting tick marks (✓) in the appropriate boxes.

a. Phenotype of hairless elephants that cannot whistle is lethal.

b. Traits of body hair and whistling do not follow Mendelian patterns of inheritance.

c. The two genes are very closely linked and cannot segregate.

d. The gene controlling the ability to whistle shows incomplete dominance

Ans.

	a.	b.	c.	d.
Can be inferred	✓			
Cannot be inferred		✓	✓	✓

37. Ladybird beetle is your model organism. You have identified three autosomal recessive traits. Ladybirds homozygous for hb^- mutation are "hump-backed" (wild-types are straight-backed); those homozygous for bl^- mutation are "blistery-winged" (wild-types are smooth-winged); and those homozygous for se are "stubby-legged" (wild-types are long-legged). You mate two true-breeding strains, and all the F1 progeny are straight-backed, smooth-winged and long-legged. You then mate F1 females to males that are hump-backed, blistery-winged and stubby-legged. The F2 population has the following phenotypes:

Phenotype	No. of Ladybirds
Hump-backed, blistery-winged and stubby-legged	26
Hump-backed, blistery-winged and long-legged	455
Hump-backed, smooth-winged and long-legged	24
Straight-backed, blistery-winged and stubby-legged	27
Straight-backed, blistery-winged and long-legged	4
Straight-backed, smooth-winged and stubby-legged	442
Straight-backed, smooth-winged and long-legged	22

From the data given above, what is the distance between hb and bl loci in centimorgan (cM)? Note that the final answer will be given marks only if calculations are shown in the box given and the final answer is filled in the blank.

Ans. __5.5_____ cM

38.

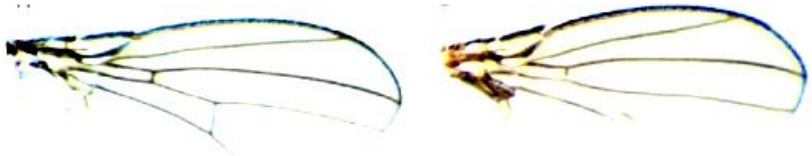

The given picture is that of a wing of Drosophila melanogaster from a fly with that with normal wings (cv^+cv^+) and that of a crossveinless (cvcv) mutant. Black body color is another Drosophila trait governed by a recessive allele (b). A cross was made between females' with normal wings and wild type body color and normal winged, black body males. The females were heterozygous for both the genes. The progeny obtained from this cross is tabulated below:

cv^+cv^+ cvcv

Males	Normal wings, wild type body color	123
	Crossveinless and black body color	125
	Normal wings and black body color	127
	Crossveinless, wild type body color	125
Females	Normal wings, wild type body color	244
	Normal wings and black body color	256

Based on the results, indicate whether each of the following can or cannot be concluded by putting tick marks (✓) in the appropriate boxes.

a. The alleles *cv* and b assort independently.

b. Allele *b* is on an autosome .

c. *cv* is an X linked gene.

d. The genes for crossveinless and black body color show epistatic interactions.

Ans.

	a.	b.	c.	d.
Can be concluded	✓	✓	✓	
Cannot be concluded				✓

39.

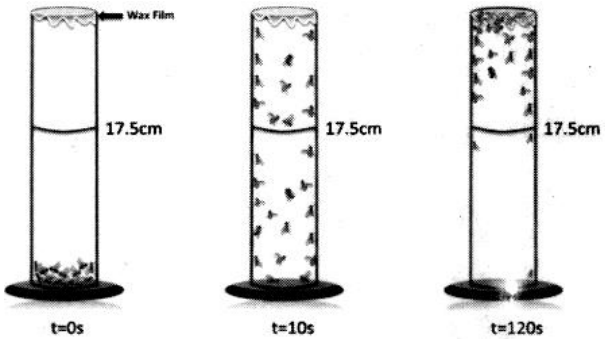

Drosophila has proven to be an excellent model system to study human neurodegenerative disorders. One of the assays used in this study is the "climbing assay". This assay measures the ability of the flies to cross a target line as shown in the figure.

While wild type flies cross the target line in about 120 sec, flies with mutation leading to neurodegenerative disorders fail to cross the line.

A researcher generated a mutant with reduced climbing ability (non-climber phenotype). Analysis also showed that in this mutant stock there was nonsense mutation in gene 'A', The mutated allele is denoted as 'a'. In order to find out if this mutation is responsible for the non-climber phenotype the researcher crossed the mutants to wild type flies. The F 1 flies showed no climbing defect. The F1 flies were sib-mated. If the nonsense mutation in gene A is responsible for the non-climber phenotype, mark each of the following statements as true or false by putting tick marks (✓) in the appropriate boxes.

a. The F_2 progeny would consist of climbers that can have normal as well as mutant allele while non-climbers would have mutant alleles only.

b. Among the climbers in the F_2 progeny, the-number of individuals that carry a mutant allele will be less than that of those that carry a normal allele.

c. All non-climbers in the F_2 progeny are homozygous for the nonsense mutation.

Ans.

	a.	b.	c.
True	✓		✓
False		✓	

40. In continuation with Q. 39, 1000 climbers which had the nonsense mutation were randomly mated with 1000 climbers without the nonsense mutation. The progeny obtained was again allowed to mate randomly. Given that only 20% of the non-climbers are fertile, what percentage of progeny is expected to be non-climbers?

Note that the final answer will be given marks only if calculations are shown in the box given and the final answer is filled in the blank. Give your answer upto 2 decimal places.

Ans. ____4.41_____%

ECOLOGY (20.5 points)

41.

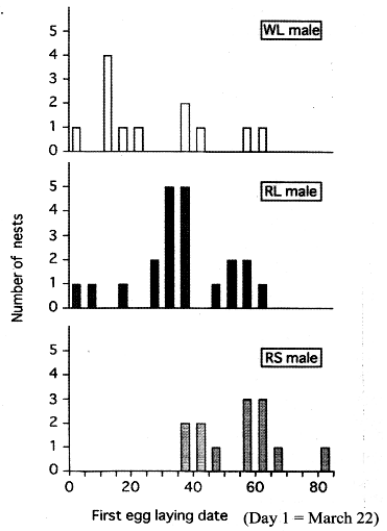

Asian Paradise Flycatcher (*Terpsiphone paradisi*) shows two colour morphs in males-white and rufous. A study was conducted using White males with Long tail (WL), Rufous males with Long tail (RL) and Rufous males with Short tails (RS). RS males look similar to females. Breeding activity of these birds was studied to evaluate the adaptive significance of colour dimorphism in male birds. The date of laying the first egg is recorded in various nests of three types of pairs. The observations are depicted in the picture below.

Based on the data, mark the following interpretations as true or false by putting tick marks (✓) in the appropriate boxes.

a. RS males are least preferred by females and those that pair with them are probably first-time breeders.

b. Long tail and rufous colour have equal adaptive advantage in ensuring successful nesting.

c. Length of tail in male has a greater significance in mate selection as compared to colour of the male

Ans.

	a.	b.	c.
True	✓		✓
False		✓	

42.

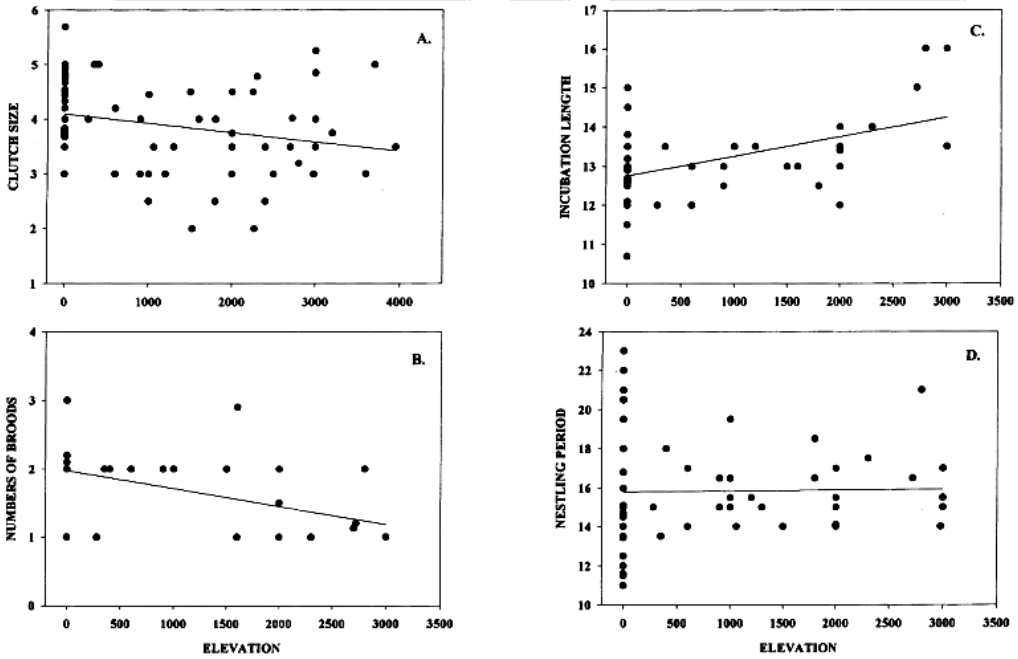

Finches are seed-eating birds that are found in a wide variety of habitats including higher altitudes. To understand the effect of altitude on the life history of these birds, the clutch size, the number of broods, the length of incubation time and that of nestling period were compared for species occupying different altitudinal habitats. The observations are plotted in the graphs shown

Mark the following interpretations as true or false by putting tick marks (✓) in the appropriate boxes.

a. The nestling period of high-elevation species is longer than that of low –elevation species.

b. Changes in ecological conditions along elevation gradient could favour population divergence in finches.

c. At higher elevations, finches have smaller clutches, produce fewer broods and have longer incubation periods.

d. Ecological changes that occur with altitudinal gradient could favour allopatric speciation among high altitude finch populations.

Ans.

	a.	b.	c.	d.
True		✓	✓	
False	✓			✓

43.

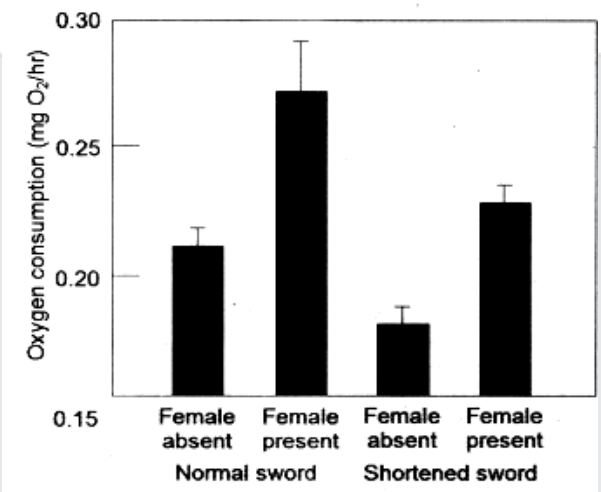

Ecologist Alexandra Bosolo undertook a series of experiments with a species of swordtail fish, *Xiphophorus montezumae*. The males of this species have an asymmetric caudal fin as a result of an extended sword-like extension and the presence of this sword increases the mating success of the fish. The experiments were designed to quantify the metabolic costs of the sword fins during two types of swimming - routine (which occurs in the absence of females) and courtship (occurs when females are present) swimming. The experiments were carried out with groups of male fish with and shortened sword fins (i.e. the sword fins were surgically shortened). The results of the experiments are represented in the graph.

Indicate whether each of the following statements is true or false by putting tick marks (✓) in the appropriate boxes.

a. The rate of increase in oxygen consumption due to courtship swimming in the group with normal sword is greater than the increase in the group with shortened sword.

b. Energy cost for males with normal swords is significantly higher than that for males with shortened swords for both routine as well as courtship swimming .

c. By comparing female choice with male's metabolic cost, it can be deduced that sexual and natural selection have the same positive effect on sword evolution.

d. It is possible that the average sword length of males in populations that occurs sympatrically (together) with predatory fish is significantly longer than populations where predators are not present.

Ans.

	a.	b.	c.	d.
True		✓		
False	✓		✓	✓

44.

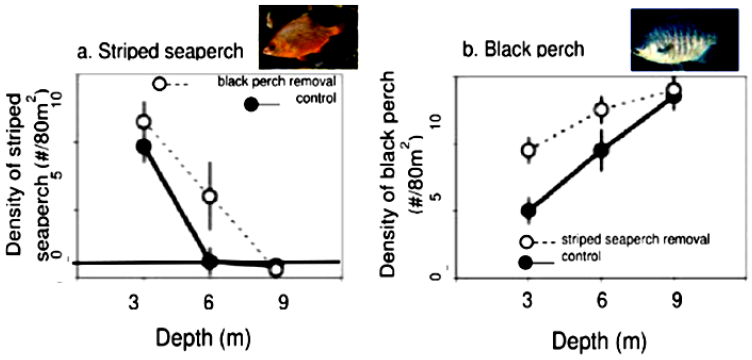

The densities of two types of fishes - striped sea perch and black perch at various depths in an aquatic habitat in the presence of both populations of fish and when each type of the fish is removed are graphically represented.

State whether each of the following statements is true or false by putting tick marks (✓) in the appropriate boxes.

a. The fundamental niche and the realized niche of the striped sea perch is the same.

b. The fundamental niche of both striped and black perch completely overlaps with each other.

c. The realized niche of the striped sea perch is shallower than that of the black perch.

d. Black perch could be a stronger competitor than striped perch at greater depths

Ans.

	a.	b.	c.	d.
True			✓	✓
False	✓	✓		

45.

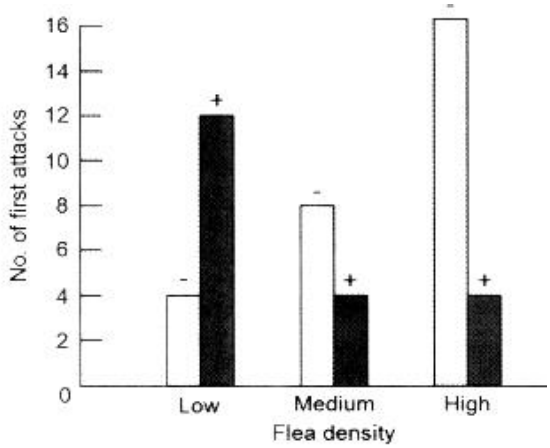

A study was carried out on stickleback fish which feed on water fleas. The water fleas are known to have natural jerky movements which could be distracting to the fish. In an experiment, hungry predatory fish were simultaneously offered flea swarms with different densities - low, medium and high density in a tank. The feeding responses (number of first attacks during feeding) of the hungry fish were recorded. The same experiment was then carried out in another tank 'with kingfisher model' flown overhead. The feeding responses of the hungry fish were recorded again. The results obtained are indicated as white bars with minus (-) sign for 'without kingfisher model' and grey bars with plus (+) sign for 'with kingfisher model' flown overhead.

State whether each of the following statements is true or false by putting tick marks (✓) in the appropriate boxes.

a. Predation on high density flea swarms is a higher cost to the fish in the presence of its Predator.
b. In absence of predators, sticklebacks feed exclusively in the high density areas.
c. Feeding at lower rate allows sticklebacks to keep watch for danger.
d. Getting a lot of food overrides distraction during feeding in sticklebacks.

Ans.

	a.	b.	c.	d.
True	✓		✓	
False		✓		✓

46.

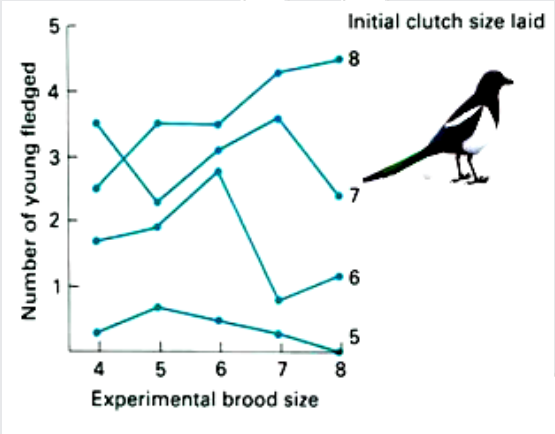

An ecologist carried out experiments to study the differences in clutch sizes in magpies, *Pica pica* and the effect of the clutch sizes on the raising of the young. Initial clutch size is the number of eggs laid by a bird in nature. These brood sizes were experimentally reduced or enlarged by removal or addition of eggs respectively. The results of the experiments are shown in the graph

State whether each of the following statements is true or false by putting tick marks (✓) in I the appropriate boxes.
a. As clutch sizes are experimentally made larger, survivability of young always goes on decreasing.
b. Observed natural clutch sizes could vary depending on the feeding conditions in different /territories.
c. Efficiency of raising young is highest when experimental brood size matches the initial clutch-size laid in most groups.
d. Experimental brood size smaller than initial clutch size laid always gives the lowest efficiency of raising young.

Ans.

	a.	b.	c.	d.
True		✓	✓	
False	✓			✓

47. In prey-predator relationships, it is expected that natural selection would increase the efficiency with which predators detect and capture prey. On the other hand, one would also expect improvement in the prey's ability to avoid detection and capture. Some predator activities are tabulated below. Choose from the choices given for predator adaptations and counter-adaptations by prey and fill in the table with appropriate numbers and alphabets respectively. Note: Use each option only once in the table.

(0.5 point will be awarded for each completely correct box)

Options for predator adatations:

I. Subduing skills

II. Motor skills (speed and agility)

III. Improved visual acuity

IV. Detoxification ability

V. Weapons of offence

VI. Learning (to differentiate)

Options for counter-adaptations by prey:

A. 'Startle' response

B. Crypsis

C. Spines/tough integument.

D. Escape flights

E. Mimicry

F. Spacing out

Ans.

No.	Predator activity	Predator adaptations	Counter-adaptation by prey
1	Searching for prey	III	B, F
2	Recognition of prey	VI	E
3	Catching prey	II, V	A, D
4	Handling prey	I, IV	C

48.

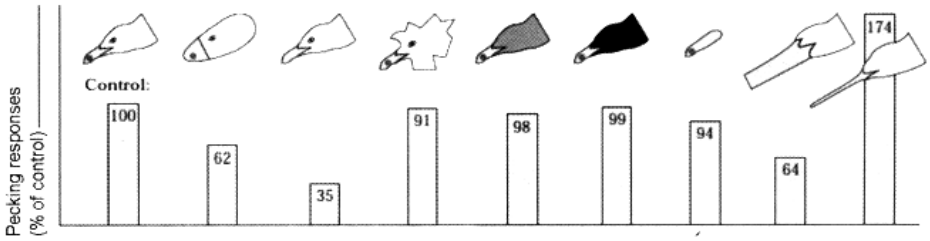

Tinbergen and A. C. Perdeck carefully examined the releasers (sign stimuli) involved in the interaction' between Herring gulls and their chicks during feeding. They carried out a series of experiments with paper cut-out models of gull heads with many variations which were presented to naive newly-hatched gull chicks and the pecking response to each model was counted. The results are shown below.

Indicate whether each of the following statements is true or false by putting tick marks (✓) in the appropriate boxes.

a. A realistic head shape is as important as a dot for generating a response.

b. Head colour has no effect on the ability of a dot to stimulate the pecking response.

c. A dot alone is sufficient to give the highest response by the chicks.

d. The experiment demonstrates associative learning behaviour in the chicks.

e. Slender long bill elicits a stronger response than a realistic head shape.

f. Presence of a long thin bill elicits a comparable response as a short bill with a dot.

Ans.

	a.	b.	c.	d.	e.	f.
True		✓			✓	
False	✓		✓	✓		✓

49.

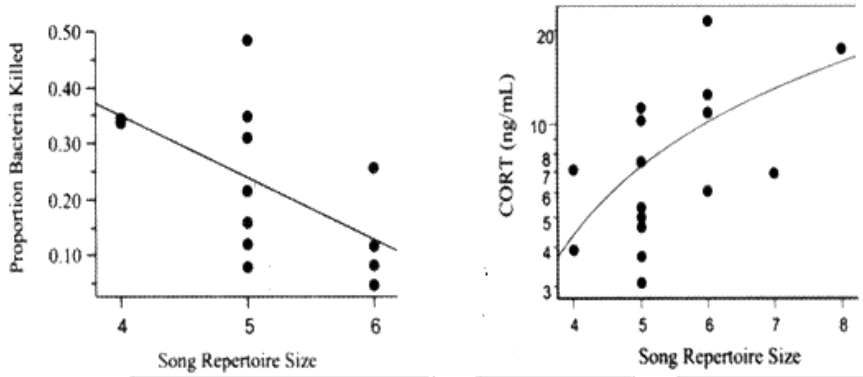

In a study with male Brown-headed Cowbirds, birds with different repertoire sizes were sampled. Song repertoire size of a bird is defined as the unique number of songs played by an individual. When the serum antibacterial activity and serum cortisol levels of these birds were measured, the following graphs were obtained.

State whether the following statements are true or false by putting tick marks (✓) in the appropriate boxes.

a. Serum cortisol levels are likely to show positive correlation with immune function of the bird.

b. Male cowbirds with larger repertoires are likely to be engaged in more aggressive interactions with other males as compared to those with smaller repertoires.

c. Energy expended in aggressive encounter is likely to affect the immune function adversely.

d. A larger repertoire is likely to correlate with the reproductive success of the bird.

Ans.

	a.	b.	c.	d.
True		✓	✓	✓
False	✓			

BIOSYSTEMATICS (2 points)

50.

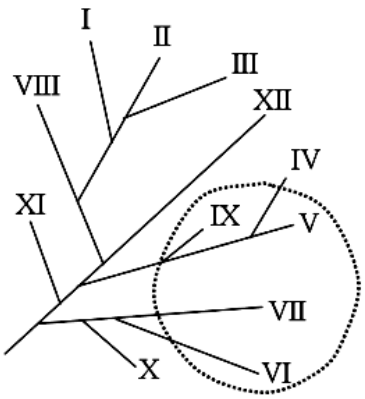

Consider the phylogenetic tree given below, with some species marked with in a circle.

Mark whether the following statements are true or false by putting tick marks (✓) in the appropriate boxes.

a. Including 'IV' and 'X' in the circle will make the species within the circle a monophyletic group

b. Excluding 'VI' and, 'VII' from the circle and including 'IV' will make the species within, the circle a monophyletic group

c. Including 'XII', 'IV' and 'X' in the circle will make the species within the circle a monophyletic group,

d. Including all the species currently within the circle and all those outside the circle will form a monophyletic group

Ans.

	a.	b.	c.	d.
True		✓		✓
False	✓		✓	

Resonance®
Educating for better tomorrow

ADMISSION OPEN FOR
OFFLINE / ONLINE
Learning Programs

Class 5th to 12th

TARGET

JEE Main & Advanced

NEET

Pre-Foundation

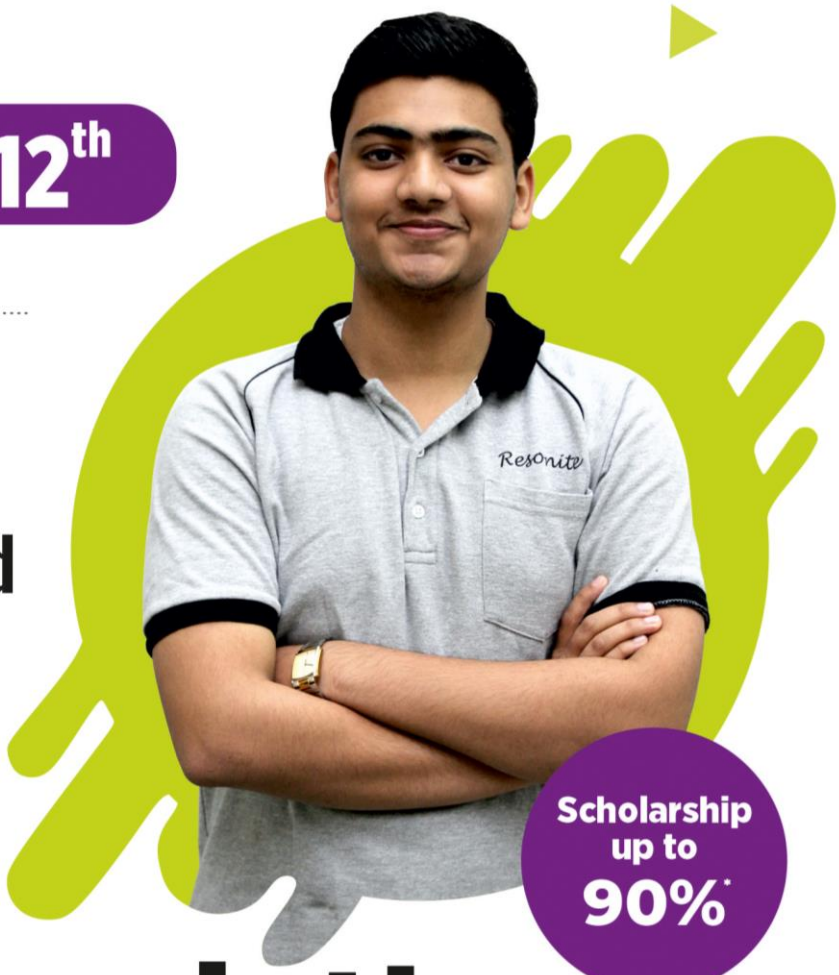

Scholarship up to 90%*

*T & C Apply

ResoNET Dates: 20th & 27th March 2022

RESONANCE EDUVENTURES LTD.
Registered & Corporate Office: CG Tower, A-46 & 52, IPIA, Near City Mall, Jhalawar Road, Kota (Rajasthan) - 324005
Tel. No.: 0744-2777777, 2777700 | CIN: U80302RJ2007PLC024029 | Toll Free : 1800 258 5555